Geometry (G-SRT.5)
Unit 8 WS1

Name: _____
Date: _____ Period: _____

1. Simplify the radicals.

a. $\sqrt{96}$ b. $\sqrt{361}$ c. $\sqrt{54}$ d. $\sqrt{242}$

2. Find the missing variable. Leave answers as simplified radicals – NO Decimals!

a.

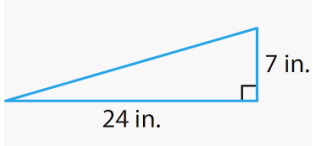

b.

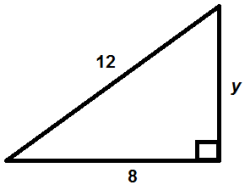

c.

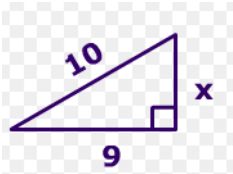

d.

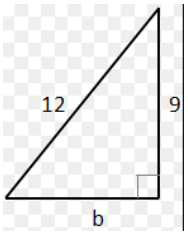

3. a. Find the slope of the line through the points A(3,6) and B(4,-7)

b. Write the equation of a line parallel to this line with y-intercept 5.

c. Find the distance between these points.

d. Find the midpoint between these points.

Find the missing variables.

4.

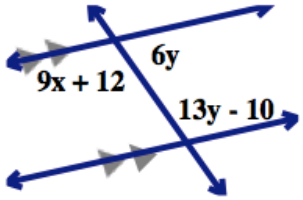

5.

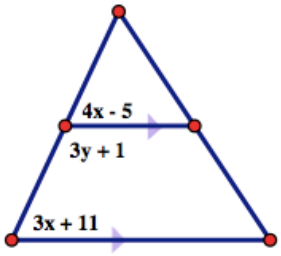

6.

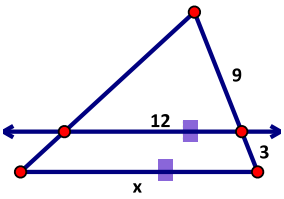

7.

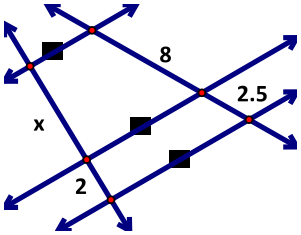