Geometry (G.GPE.B.4/5)

Unit5 Notes4: Coordinate Geometry Formulas Graphic Organizer

Name: _____

Date: _____ Period: _____

Slope	Distance/Length	Midpoint
1.	**1.**	
2.		
3.	**2.**	
4.		

Writing Equations of Lines:	
<u>Step One:</u>	**<u>Step Two:</u>**

Geometry (G.CO.11)

Unit 5: Parallelograms Graphic Organizer

Properties of Parallelograms:	
1.	
2.	
3.	
4.	
5.	

Proving Quadrilaterals are Parallelograms:	
1.	
2.	
3.	
4.	
5.	